Community Referee program

Community Referee Workbook

Basketball
everyone's game

Today we will learn to:

- What a Community Badge referee needs to do before and after the game
- Working with your partner to cover the whole court
- Managing players, coaches and spectators
- How to make sure the game is played safely
- More rules

My notes:

1. What should you do before starting the game

   a. _____

   b. _____

   c. _____

   d. _____

   e. _____

2. What size ball would you use for U16 boys and U16 girls?

   U16 Boys: a) 5 b) 6 c) 7

   U16 Girls: a) 5 b) 6 c) 7

3.

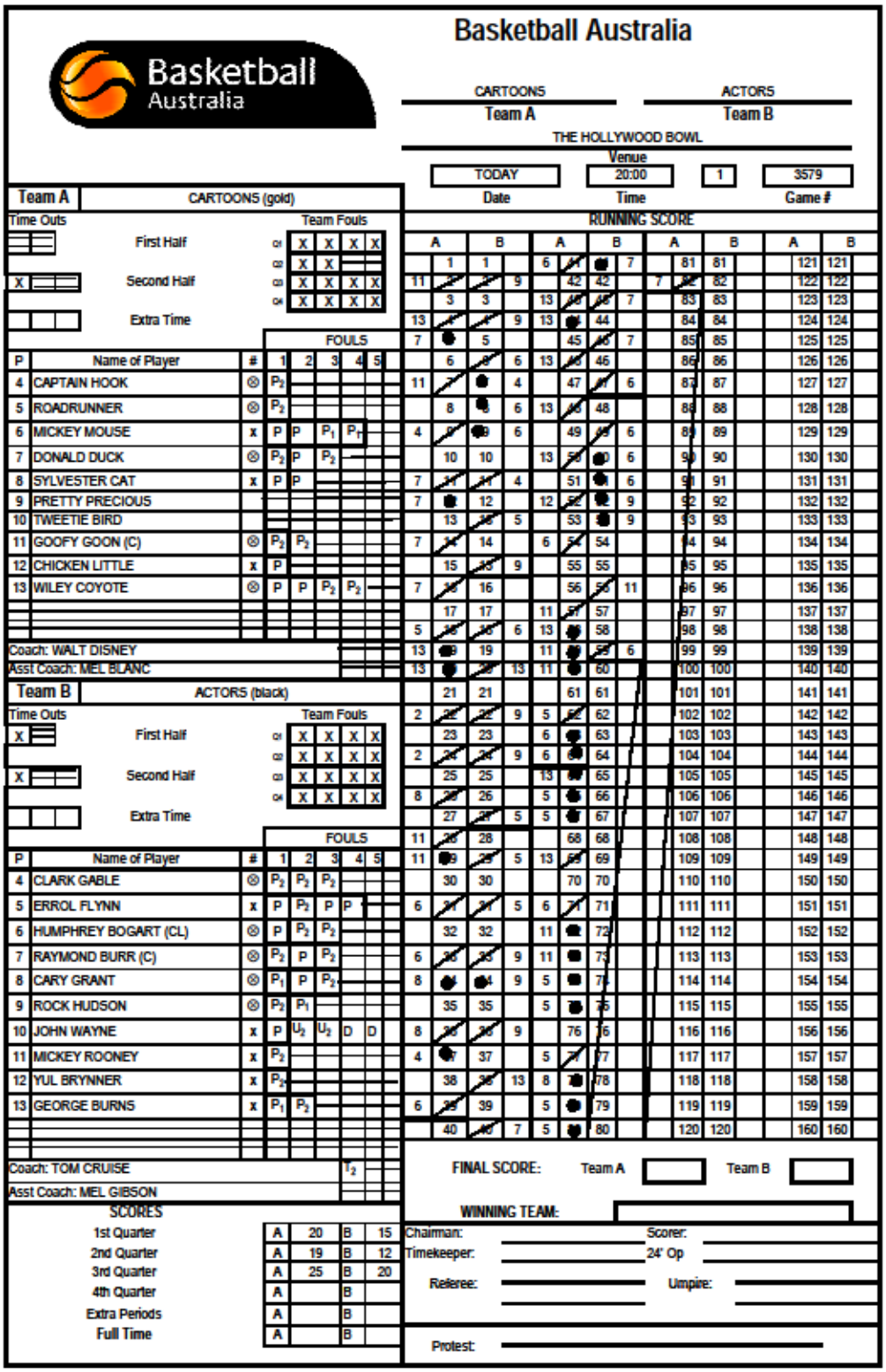

Complete the FIBA scoresheet.....

Basketball Australia

Basketball Australia

CARTOONS — Team A | ACTORS — Team B

THE HOLLYWOOD BOWL — Venue

TODAY — Date | 20:00 — Time | 1 | 3579 — Game #

Team A — CARTOONS (gold)

Time Outs: First Half X; Second Half X; Extra Time

Team Fouls: Q1 X X X X; Q2 X X; Q3 X X X X; Q4 X X X X

P	Name of Player	#	1	2	3	4	5
4	CAPTAIN HOOK	⊗	P_2				
5	ROADRUNNER	⊗	P_2				
6	MICKEY MOUSE	x	P	P	P_1	P_1	
7	DONALD DUCK	⊗	P_2	P	P_2		
8	SYLVESTER CAT	x	P	P			
9	PRETTY PRECIOUS						
10	TWEETIE BIRD						
11	GOOFY GOON (C)	⊗	P_2	P_2			
12	CHICKEN LITTLE	x	P				
13	WILEY COYOTE	⊗	P	P	P_2	P_2	

Coach: WALT DISNEY

Asst Coach: MEL BLANC

Team B — ACTORS (black)

Time Outs: First Half X; Second Half X; Extra Time

Team Fouls: Q1 X X X X; Q2 X X X X; Q3 X X X X; Q4 X X X X

P	Name of Player	#	1	2	3	4	5
4	CLARK GABLE	⊗	P_2	P_2	P_2		
5	ERROL FLYNN	x	P	P_2	P	P	
6	HUMPHREY BOGART (CL)	⊗	P	P_2	P_2		
7	RAYMOND BURR (C)	⊗	P_2	P	P_2		
8	CARY GRANT	⊗	P_1	P	P_2		
9	ROCK HUDSON	⊗	P_2	P_1			
10	JOHN WAYNE	x	P	U_2	U_2	D	D
11	MICKEY ROONEY	x	P_2				
12	YUL BRYNNER	x	P_2				
13	GEORGE BURNS	x	P_1	P_2			

Coach: TOM CRUISE — T_2

Asst Coach: MEL GIBSON

RUNNING SCORE

A	B	A	B	A	B	A	B
1	1	6	7	81	81	121	121
11	9	42	42	7	82	122	122
3	3	13	7	83	83	123	123
13	9	13	44	84	84	124	124
7	5	45	7	85	85	125	125
6	6	13	46	86	86	126	126
11	4	47	6	87	87	127	127
8	6	13	48	88	88	128	128
4	6	49	6	89	89	129	129
10	10	13	6	90	90	130	130
7	4	51	6	91	91	131	131
7	12	12	9	92	92	132	132
13	5	53	9	93	93	133	133
7	14	6	54	94	94	134	134
15	9	55	55	95	95	135	135
7	16	56	11	96	96	136	136
17	17	11	57	97	97	137	137
5	6	13	58	98	98	138	138
13	19	11	6	99	99	139	139
13	13	11	60	100	100	140	140
21	21	61	61	101	101	141	141
2	9	5	62	102	102	142	142
23	23	6	63	103	103	143	143
2	9	6	64	104	104	144	144
25	25	13	65	105	105	145	145
8	26	5	66	106	106	146	146
27	5	5	67	107	107	147	147
11	28	68	68	108	108	148	148
11	5	13	69	109	109	149	149
30	30	70	70	110	110	150	150
6	5	6	71	111	111	151	151
32	32	11	72	112	112	152	152
6	9	11	73	113	113	153	153
8	9	5	74	114	114	154	154
35	35	5	75	115	115	155	155
8	9	76	76	116	116	156	156
4	37	5	77	117	117	157	157
38	13	8	78	118	118	158	158
6	39	5	79	119	119	159	159
40	7	5	80	120	120	160	160

FINAL SCORE: Team A ____ Team B ____

WINNING TEAM: ____

Chairman: ____ Scorer: ____

Timekeeper: ____ 24' Op ____

Referee: ____ Umpire: ____

Protest: ____

SCORES

1st Quarter	A	20	B	15
2nd Quarter	A	19	B	12
3rd Quarter	A	25	B	20
4th Quarter	A		B	
Extra Periods	A		B	
Full Time	A		B	

4.

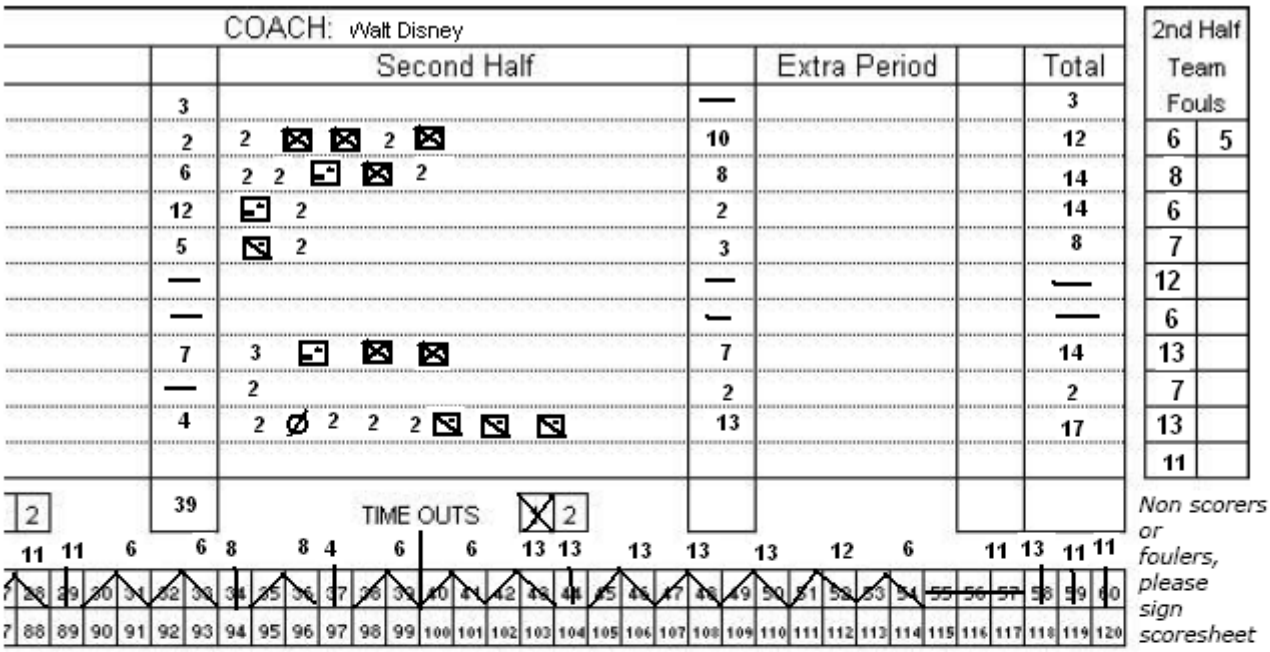

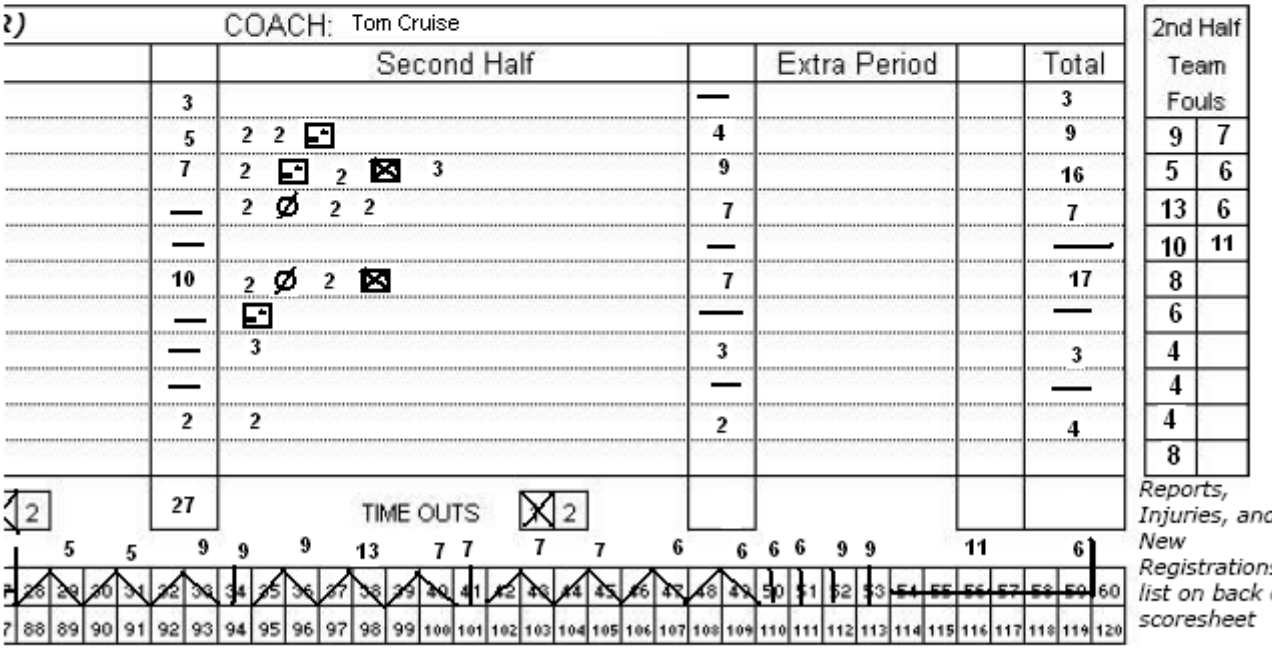

Complete the running scoresheet.....

Remarks _____ **Referee** _____

Umpire _____ **Scorer** _____

5. What is the position called where a referee is situated in front of the play?

_____

_____

6. What is the position called where the referee is situated behind the play?

_____

_____

7. When the ball is tapped in the jump ball where does the referee nearest to the score table run?

_____

_____

8. When the ball is tapped in the jump ball where does the referee in the circle run to?

_____

_____

9.

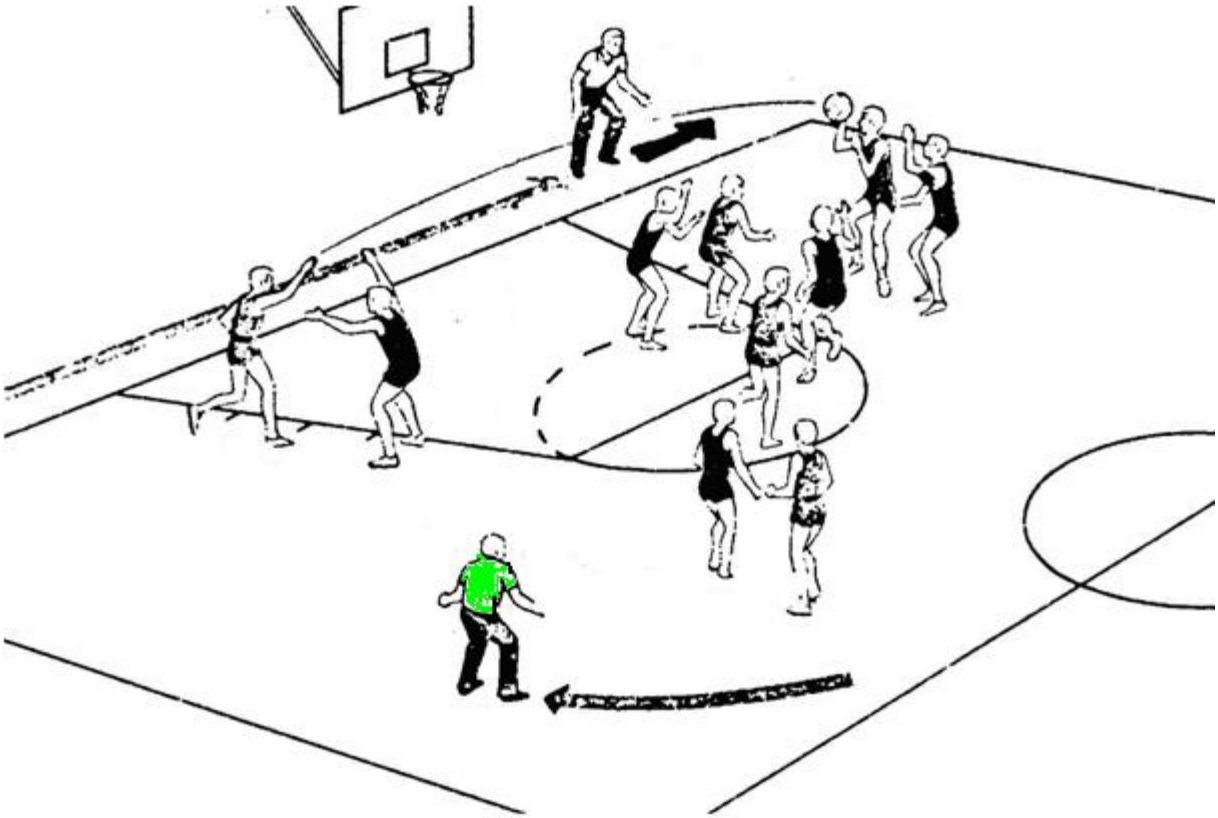

In the diagram show where each official should be looking/concentrating

10. You have made a call and a player says “that’s ridiculous, are you blind ref?” Should you:

    a) Walk away and say nothing

    b) Explain why you made the call

    c) Say “No I’m not blind”.

11. You have made a call and a coach says “ref, it looked to me like that he got the ball clean.” Should you:

    (a) Walk away and say nothing

    (b) Explain the call (eg “his hand did hit the ball but there was contact with the hip”)

    (c) Say “sit down and be quiet”

12. You have made a call and given an explanation in response to a question. The coach now says “I think your interpretation of that rule is incorrect. I thought the points of emphasis were that it would be called differently: Should you

    (a) Walk away and say nothing

    (b) Say “that’s enough coach. Any more from you and I’ll have to tech foul you”

    (c) Say “Coach, I’m happy to explain the rule at quarter time. Let’s get the game going now.”

13. Tick the examples were you would allow the play to continue until the next dead ball or turnover.

- ❑ Player is on the ground in the backcourt with a sore leg
- ❑ Player has been hit in the mouth and is bleeding
- ❑ Player has been knocked to the ground and is unconscious
- ❑ Floor is wet behind the play
- ❑ Ball comes onto the court in front of the play
- ❑ Player is screaming in pain, the ball is still in the backcourt
- ❑ The fire door exit alarm is accidently triggered
- ❑ A small child has wondered onto the court in front of the play
- ❑ Ball comes onto the court behind the play
- ❑ Six players are found to be on the court
- ❑ Players start to fight in the backcourt behind play
- ❑ The coach is yelling abuse whilst the opposition are on a fast break
- ❑ Player has lost his contact lenses behind the play

14. Match up the foul call to the picture:

Holding foul

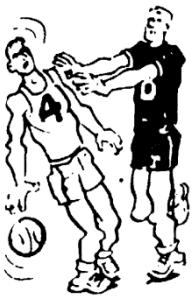

Hands foul

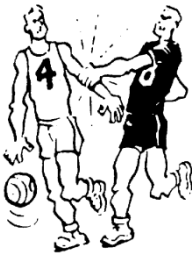

Blocking foul

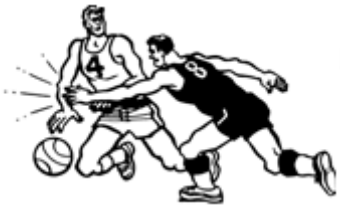

Pushing foul

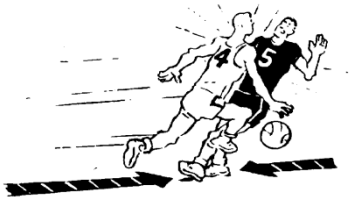

15.

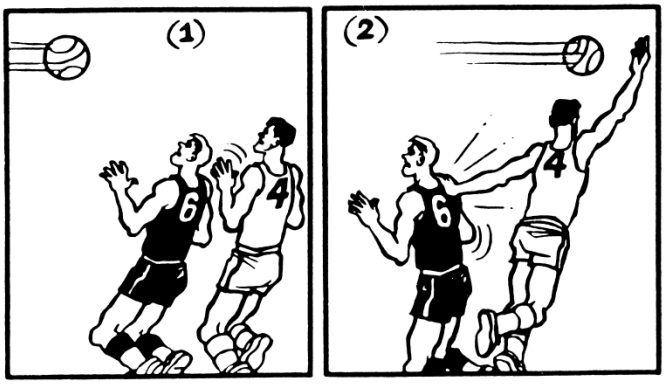

In the above diagram, who should get the foul?

6 Black / 4 White

16.

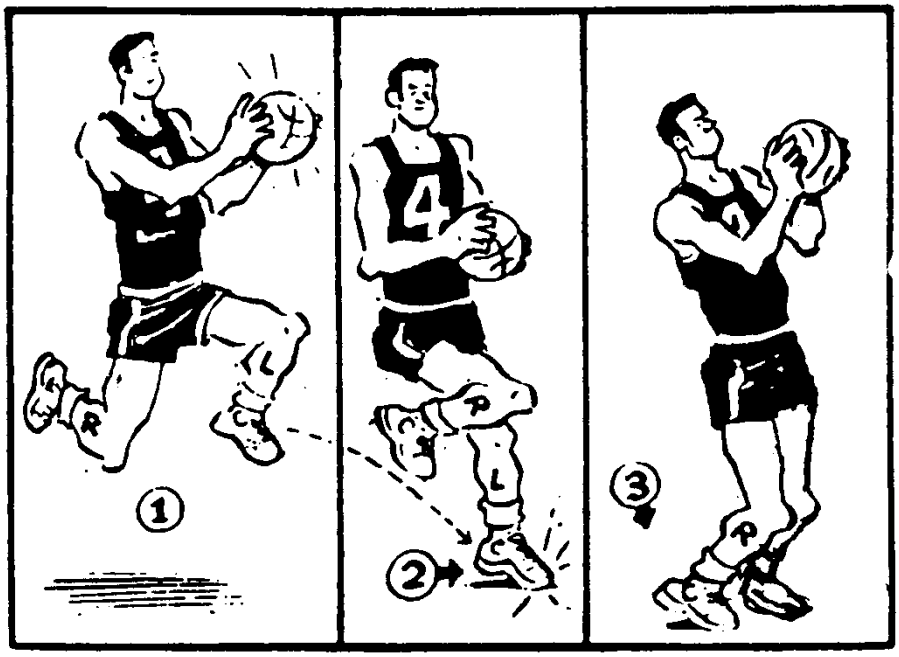

Which foot is the pivot foot?

Right / Left

17. Which sequence is legal and which one is illegal?

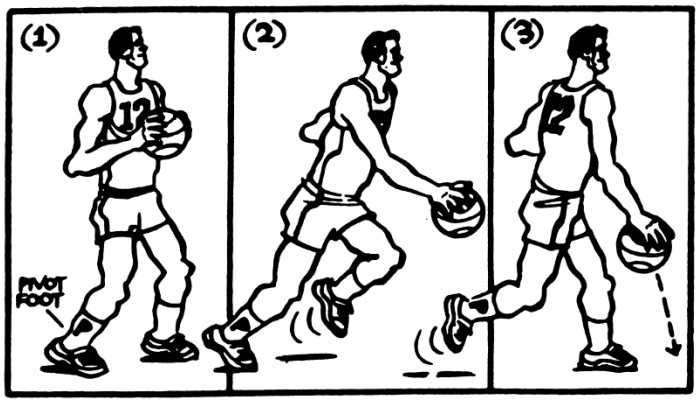

_____

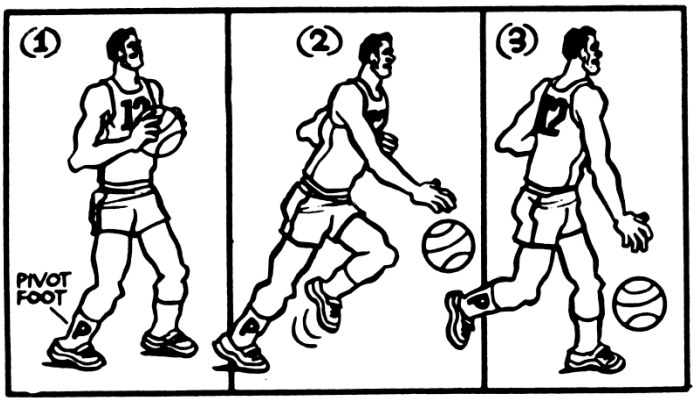

_____

18.

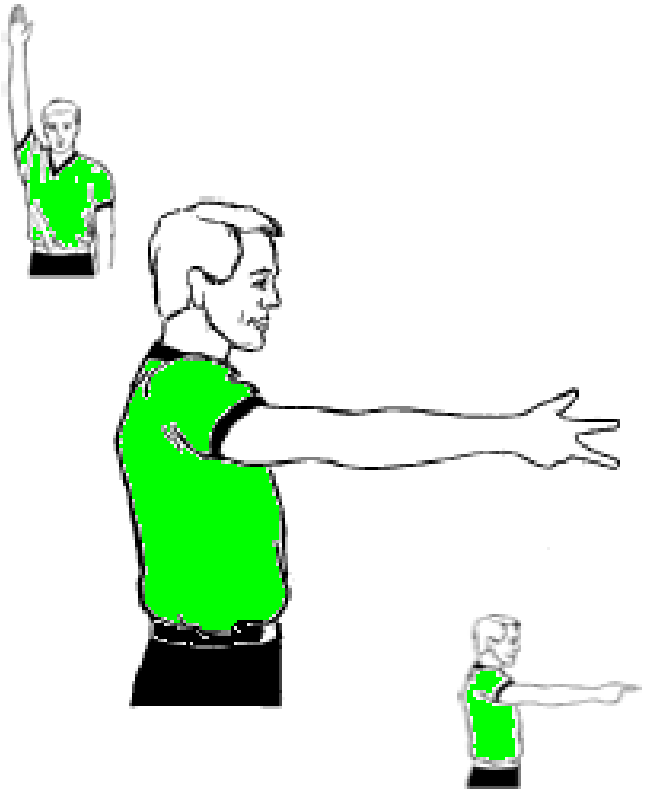

Describe the violation the player has done for this signal to be called?

_____

_____

_____

Describe the violation the player has done for this signal to be called?

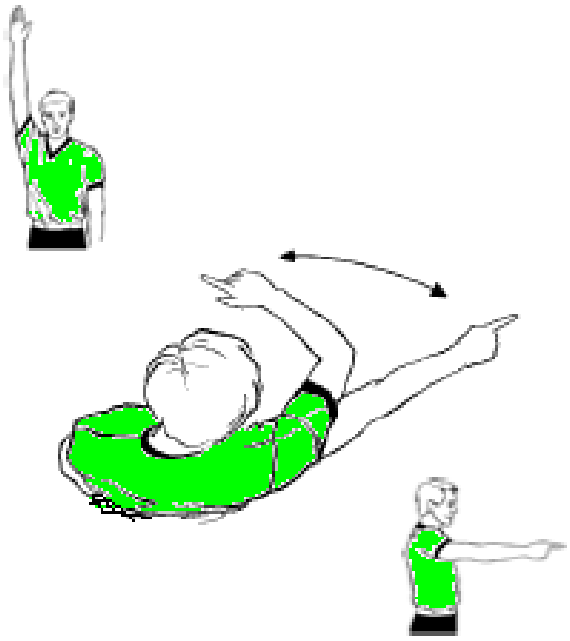

16.

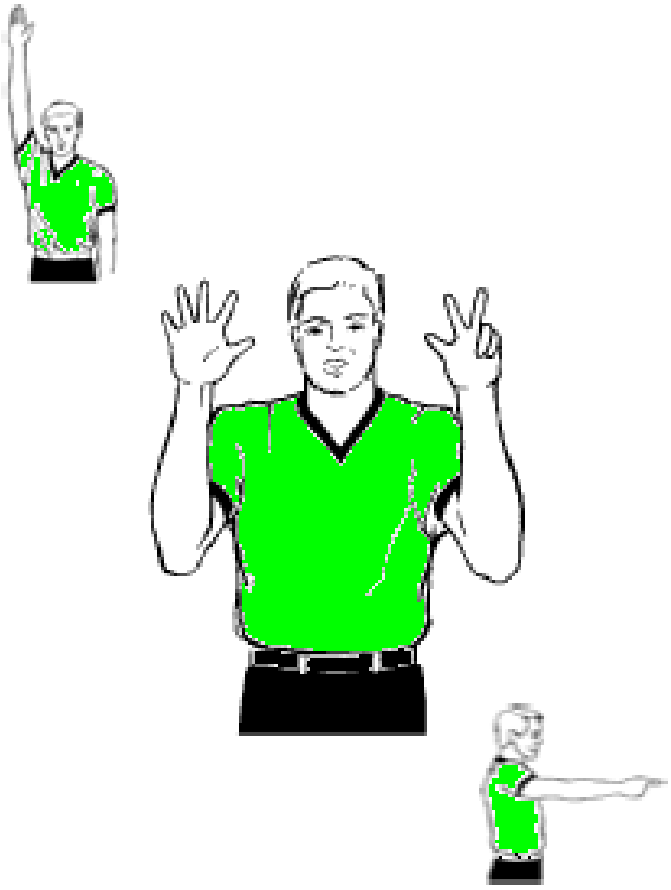

Describe the violation the player has done for this signal to be called?

_____

_____

_____